Flying On
with Number Lines

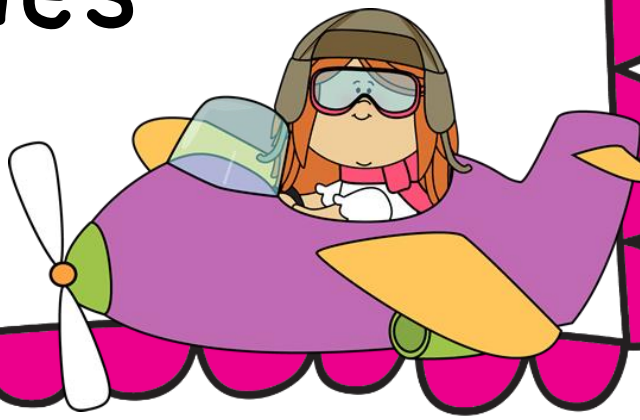

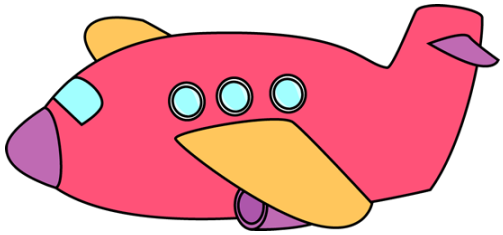

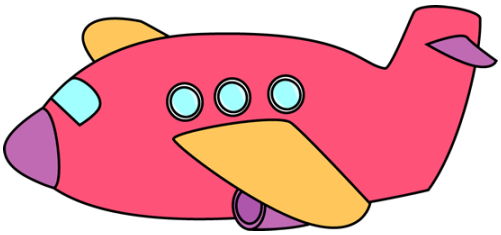

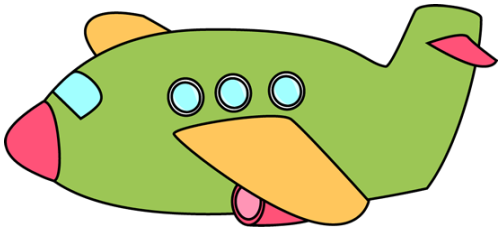

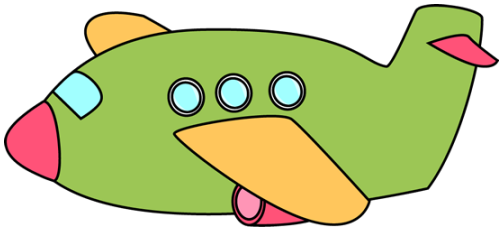

Fly the planes from cloud to cloud to add the cards.

Write the sum on the cloud next to the plane with the letter that matches the card.

© Miss Giraffe

1 2 3 4 5

6 7 8 9 10

1 2 3 4 5

6 7 8 9 10

3 + 4 =

A

5 + 1 =

B

6 + 3 =

C

7 + 2 =

D

4 + 2 =

E

2 + 6 =

F

1 + 7 =

G

2 + 3 =

H

4 + 5 =

I

5 + 5 =

J

K

5 + 3 =

L

6 + 4 =

Name _____

flying on!

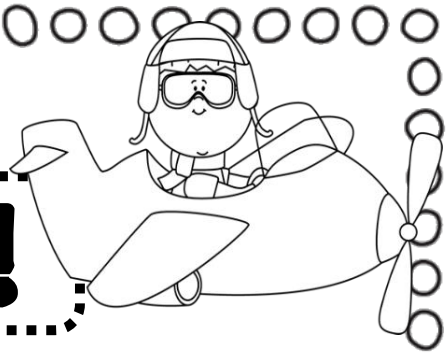

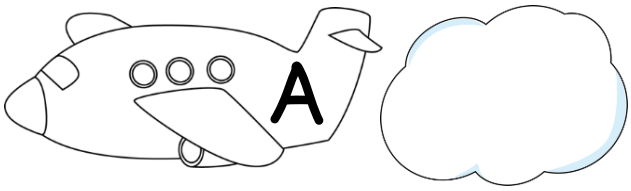

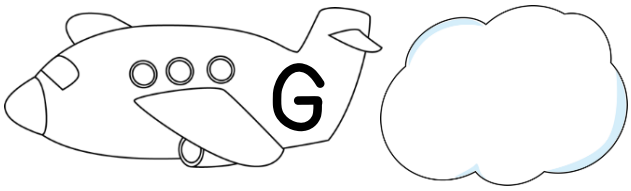

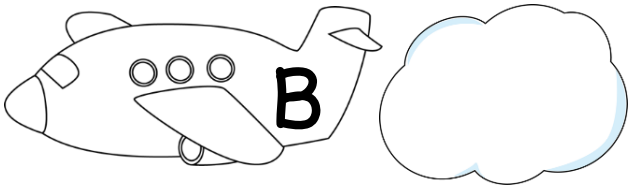

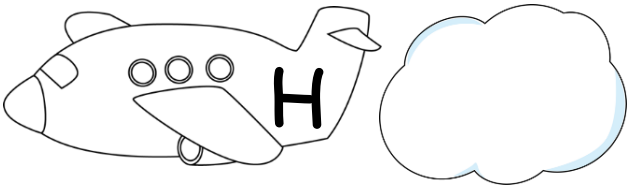

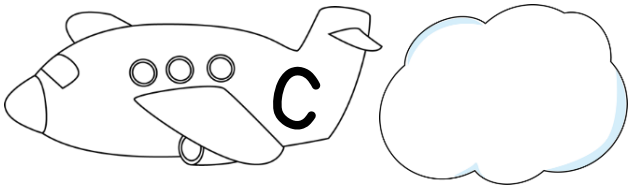

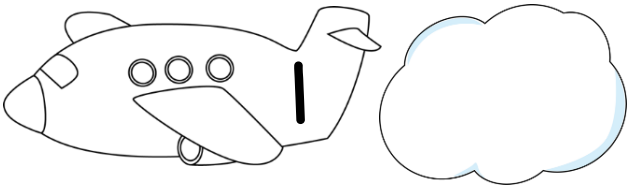

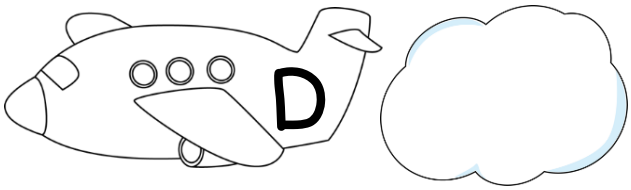

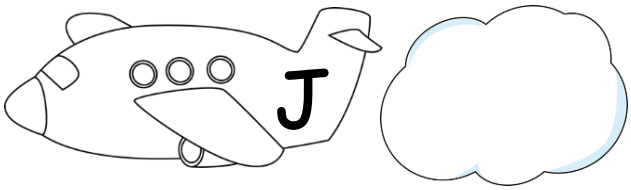

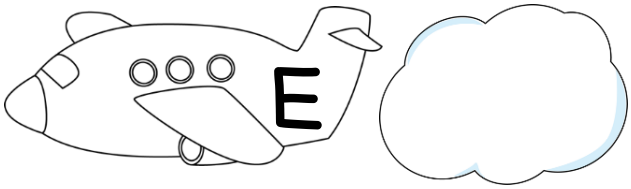

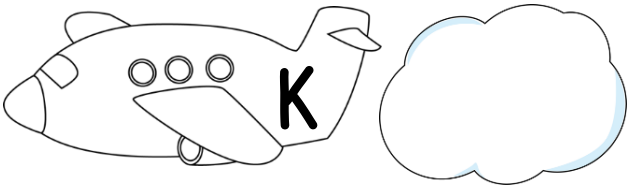

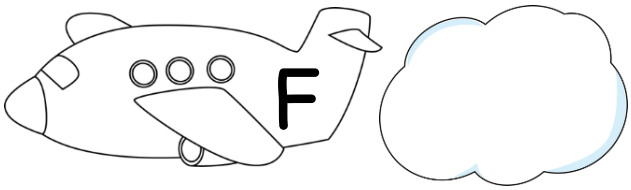

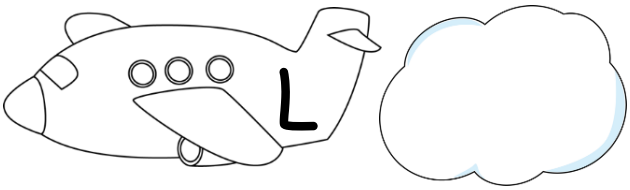